Find the diameter of each by measuring. Use centimeters. Round your answer to the nearest tenth.

1)

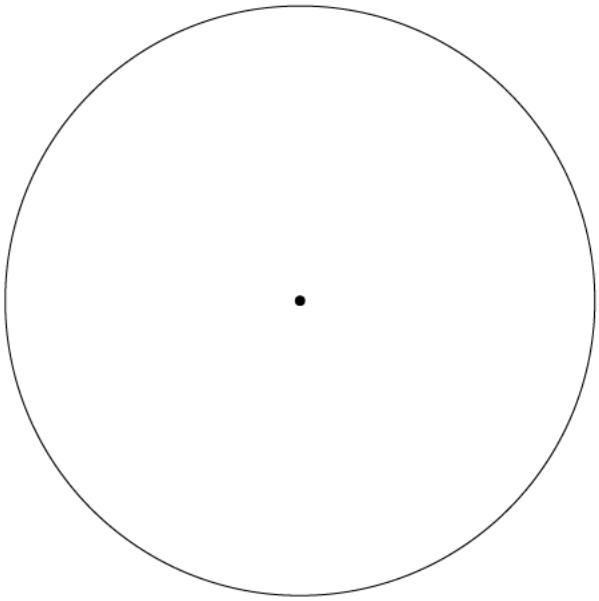

2)

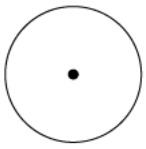

3)

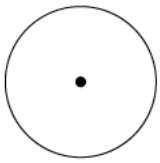

You may use this math worksheet as long as you help someone learn math. -> MATHX.NET <-

4)

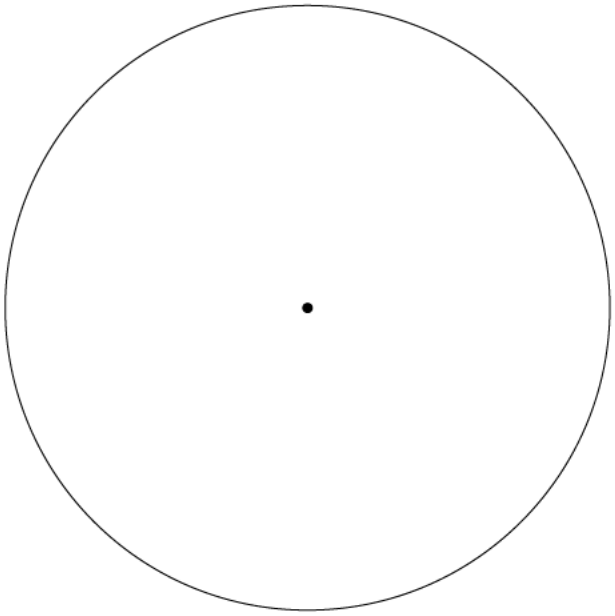

5)

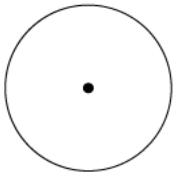

6)

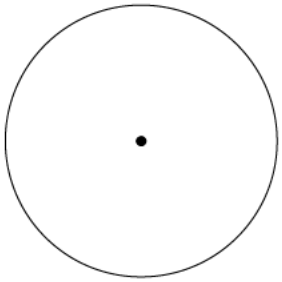

7)

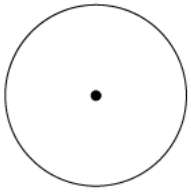

8)

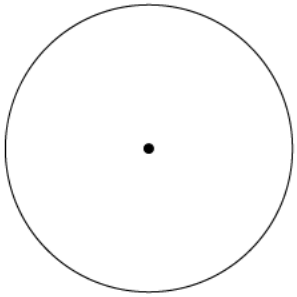

You may use this math worksheet as long as you help someone learn math. -> MATHX.NET <-

9)

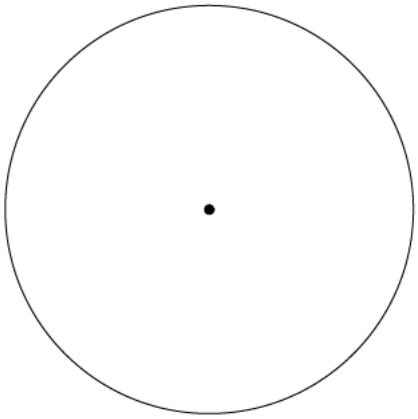

10)

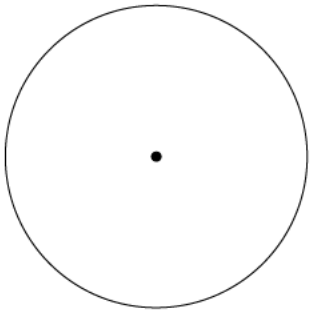

11)

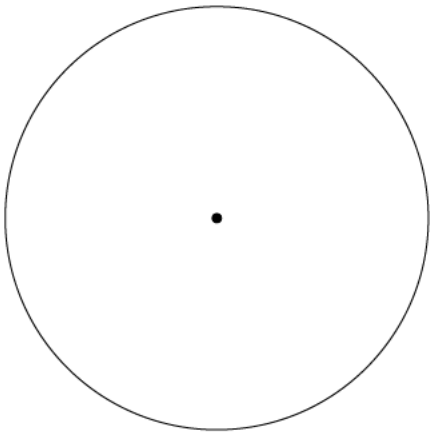

12)

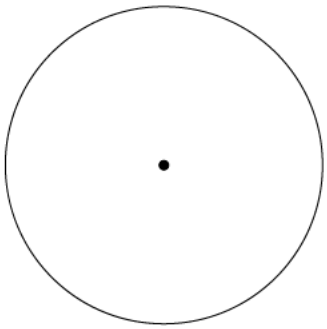

13)

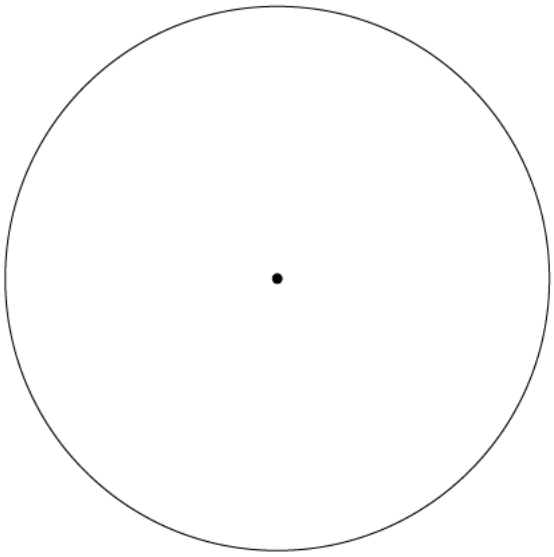

14)

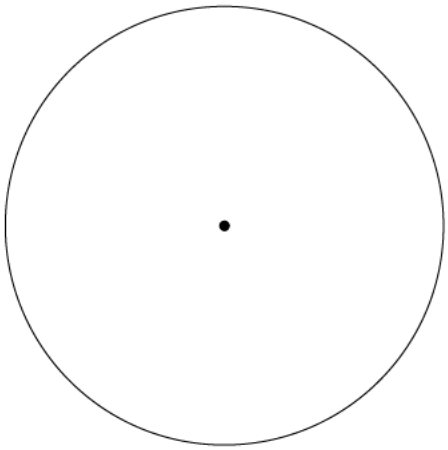

You may use this math worksheet as long as you help someone learn math. -> MATHX.NET <-

15)

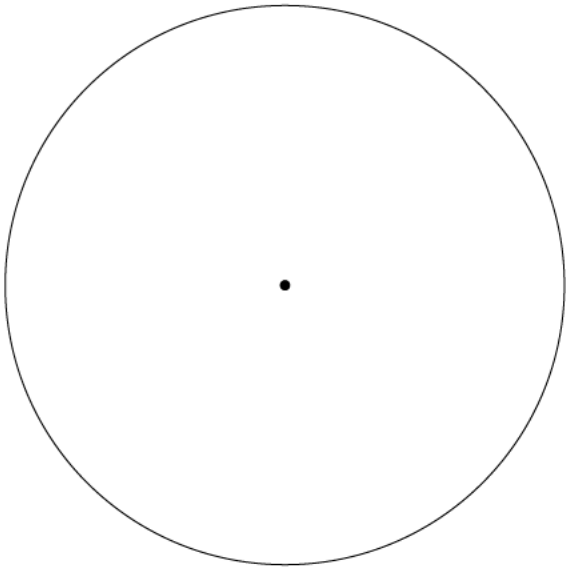

16)

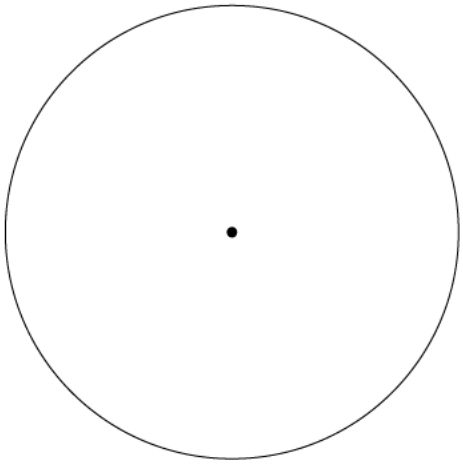

17)

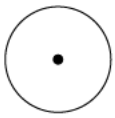

18)

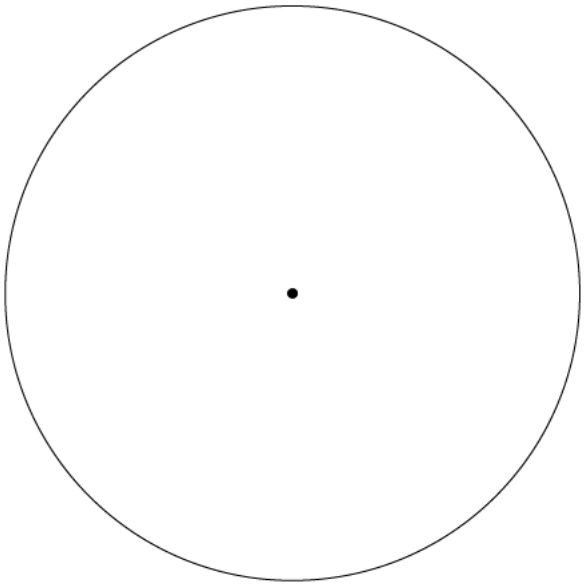

You may use this math worksheet as long as you help someone learn math. -> MATHX.NET <-

19)

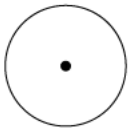

20)

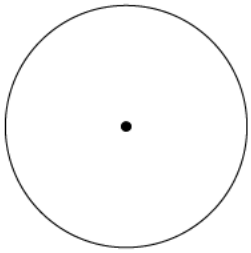

21)

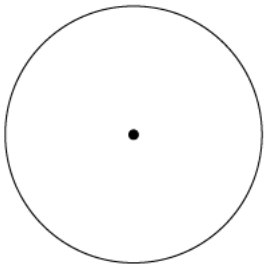

22)

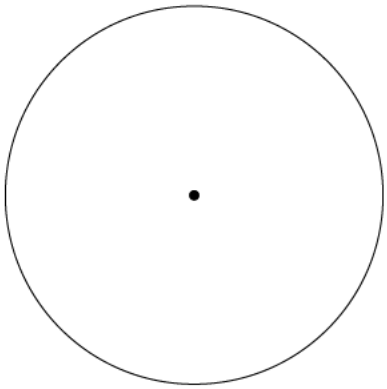

23)

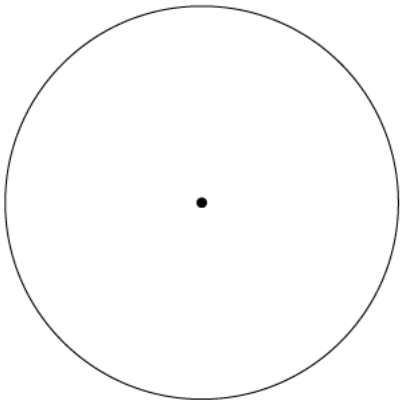

24)

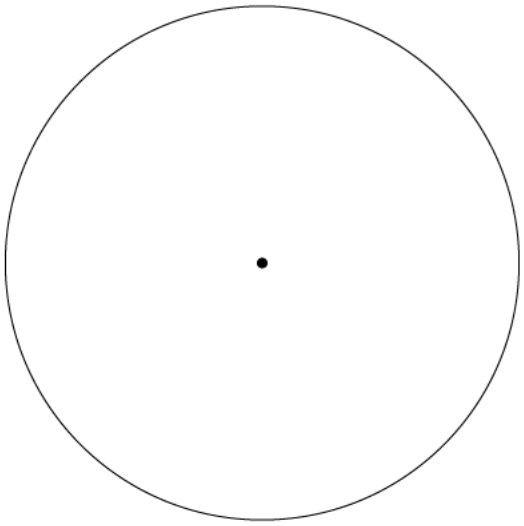

You may use this math worksheet as long as you help someone learn math. -> MATHX.NET <-

25)

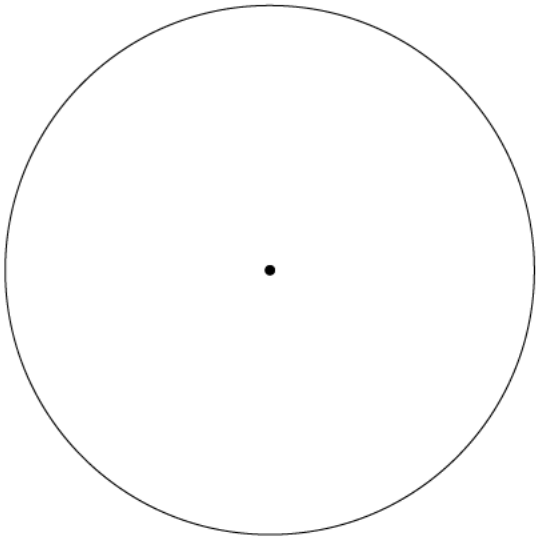

26)

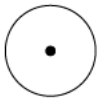

27)

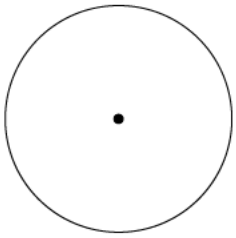

28)

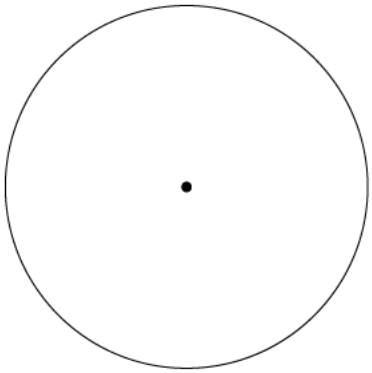

29)

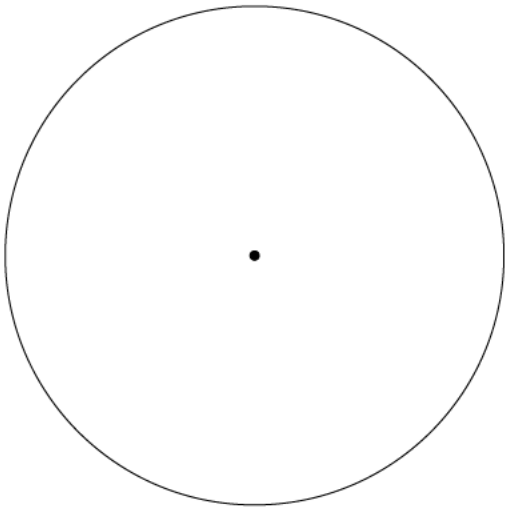

30)

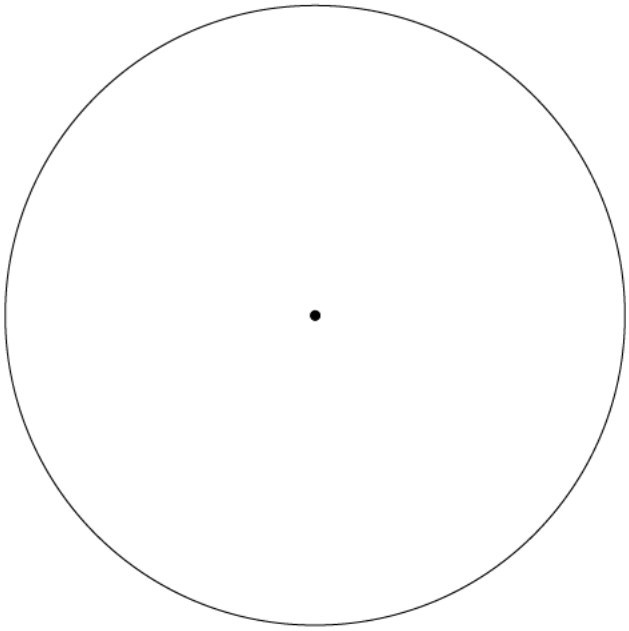

1) 7.8 cm	2) 1.8 cm	3) 2 cm	4) 8 cm
5) 2.2 cm	6) 3.6 cm	7) 2.4 cm	8) 3.8 cm
9) 5.4 cm	10) 4 cm	11) 5.6 cm	12) 4.2 cm
13) 7.2 cm	14) 5.8 cm	15) 7.4 cm	16) 6 cm
17) 1.4 cm	18) 7.6 cm	19) 1.6 cm	20) 3.2 cm
21) 3.4 cm	22) 5 cm	23) 5.2 cm	24) 6.8 cm
25) 7 cm	26) 1.2 cm	27) 3 cm	28) 4.8 cm
29) 6.6 cm	30) 8.2 cm		

You may use this math worksheet as long as you help someone learn math. -> MATHX.NET <-